SAMPLE QUESTION PAPER (2019-2020)

GEOGRAPHY (029)

CLASS-XII

Time: 3hours **Max. Marks 70**

General Instructions:

i. There are 30 questions in all.
ii. All questions are compulsory.
iii. Question numbers 1 to 18 are Multiple Choice Questions (MCQs) carrying 1 mark each. Write only the correct answer in your answer sheets.
iv. Question numbers 19 to 22 are short answer questions carrying 3 marks each. Answer to each of these questions should not exceed 80-100 words.
v. Question numbers 23 to 28 are long answer questions carrying 5 marks each. Answer to each of these questions should not exceed 150 words.
vi. Question numbers 29 and 30 are related to identification or location and labeling of geographical features on maps, carrying 5 marks each.
vii. Outline map of India and World provided to you must be attached within your answer book.
viii. Use of template or stencils for drawing outline maps is allowed.

	SECTION A	
Q1	Which one of the following is the largest linguistic group of India? a. Sino – Tibetan b. Indo – Aryan c. Austric d. Dravidian **OR** Which one of the following periods had witnessed rapid growth of population. a. Before 1921 b. 1921 - 1951 c. 1951 – 1981 d. After 1981	1
Q2	Which one of the following is the main reason for male migration in India? a. Education b. Business c. Work and employment d. Marriage	1

Apply Now

Q3	Identify the country with the highest sex ratio in the world a. Latvia b. United Arab Emirates c. Japan d. France **OR** Which one of the following figures represents the working age group of the population? a. 15 to 65 years b. 15 to 64 years c. 15 to 66 years d. 15 to 59 years	1
Q4	Which one of the following group of cities have been arranged in the sequence of their ranks i.e., 1,2,3 and 4 in size ? a. Greater Mumbai, Bangaluru, Kolkata, Chennai. b. Delhi, Greater Mumbai, Chennai, Kolkata. c. Kolkata, Greater Mumbai, Chennai, Delhi. d. Greater Mumbai, Kolkata, Delhi, Chennai. **OR** Palli and nagla belong to which one of the following rural settlements- a. Clustered b. Semi-clustered c. Hamleted d. Dispersed or isolated.	1
Q5	Which one of the following is not a Push factor? a. Water Shortage b. Medical/Educational facilities c. Unemployment d. Epidemics	1
Q6	Which one of the following best is the best description of Development? a. An increase in size b. A constant in size c. A positive change in quality d. A simple change in quality	1

Toll Free 1800 200 7000 | www.apexuniversity.co.in | Ph.: 0141-6660999

Apply Now

Q7	Which one of the following is not a Plantation Crop? a. Coffee b. Sugarcane c. Wheat d. Rubber	1
Q8	Which one of the following types of cultivation was developed by European colonists? a. Kolkhoz b. Mixed Farming c. Viticulture d. Plantation	1
Q9	Which one of the following does not follow Monoculture? a. Commercial Grain Farming b. Plantation Agriculture c. Mixed Farming d. Dairy Farming	1
Q10	Which one of the following forms of settlement develops along either side of roads, rivers or canals? a. Circular b. Linear c. Cross Shaped d. Square	1
Q11	Which one of the following types of economic activities dominates in all rural settlements? a. Primary b. Tertiary c. Secondary d. Quaternary	1
Q12	The first urban settlement to reach a population of one million was: a. Paris b. New York c. London d. Canberra	1

Toll Free 1800 200 7000 | www.apexuniversity.co.in | Ph.: 0141-6660999

Apply Now

Q13	Identify the land locked harbor from the followings- a. Vishakhapatnam b. Mumbai c. Ennor d. Haldia	1
Q14	Which one of the following is the longest national highway of India? a. NH-1 b. NH-7 c. NH-6 d. NH-8	1
Q15	Complete the following table by writing appropriate answer: ` 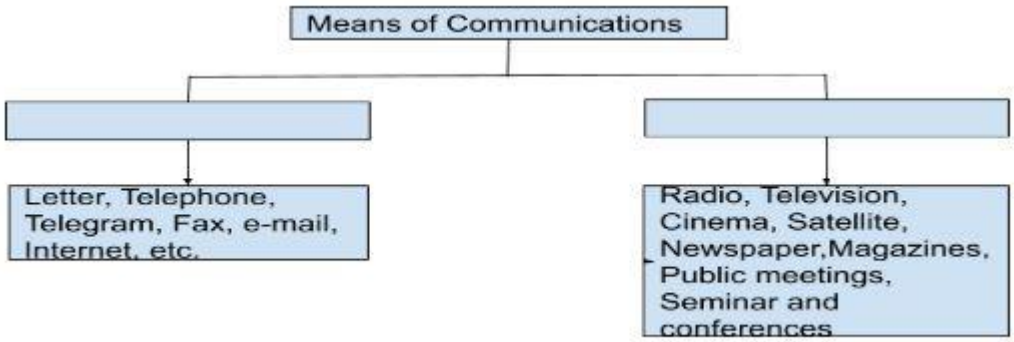 	1
Q16	Name the Headquarters of Northern Railway Zone of India a. Lucknow b. Kanpur c. New Delhi d. Chandigarh	1
Q17	Land degradation in irrigated areas is caused by which of following reason ? a. Gully erosion b. Wind erosion c. Salinization of soil d. Siltation of land	1
Q18	South-West monsoon in India coincides with which cropping season? a. Kharif b. Rabi	1

Toll Free 1800 200 7000 | www.apexuniversity.co.in | Ph.: 0141-6660999

Apply Now

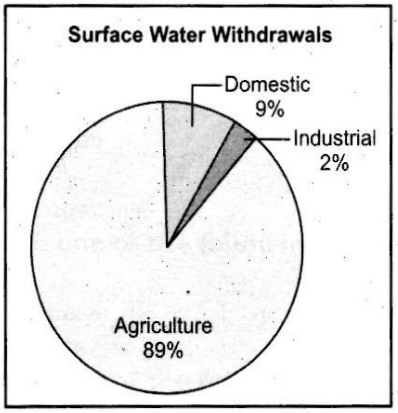

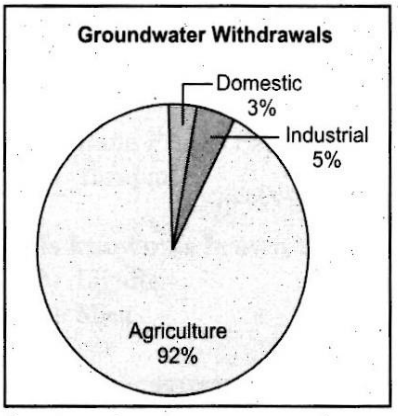

	c. Zaid d. None of the above	
	SECTION B	
Q19	"The chief gateways of the world of international trade are the harbours and ports". Justify the statement with examples.	3
Q20	How is Possibilism different from Environmental Determinism? Explain with suitable Examples.	3
Q21	Study the pie-chart given below and answer the questions that follow-	3

Source : *Earth Trend 2001, World Resource Institute, as given in Govt. of India (2002) Repor*

Fig. : Sectoral Usage of Surface Water Fig. Sectoral Usage of Groundwarter.

a. Which sector's share is the maximum in the usage of surface and ground water?
b. What is the percentage of agricultural sector in the usage of surface water and Ground water?
c. Why the development of irrigation was assigned a very high priority in the Five years plans?

For visually impaired candidates (in place of Q. No. 21)

a. Name the two sources where water is available for irrigation. — 1
b. Which sector of economy uses the maximum amount of water in our country? — 1
c. Why is development of irrigation was assigned a very high priority in five years plans? — 1

Toll Free 1800 200 7000 | www.apexuniversity.co.in | Ph.: 0141-6660999

Apply Now

Q22	'Development has direct bearings on the deteriorating human conditions'. How poor people are more affected in this process? OR Describe the concept of Human Development as defined by United Nations Development Programme (UNDP)	3
	SECTION C	
Q23	The challenge of sustainable development requires integration of quest for economic development with environmental concerns. Comprehend the statement in relation to the development of non conventional sources of energy in India by giving suitable example. **OR** Nuclear energy is replacing the conventional sources in India. Do you think it as a viable energy source of energy in future keeping in view the availability of nuclear minerals in India.	5
Q24	Study the map given below and answer the questions that follows- 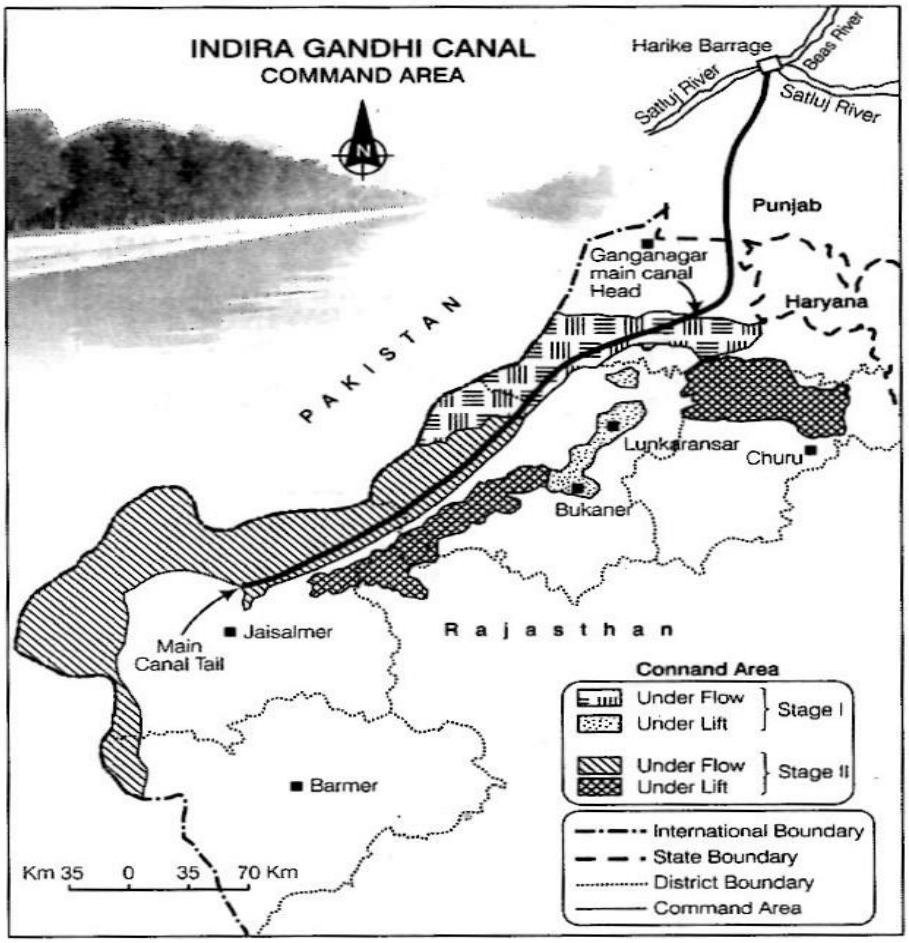 	3+2=5

Toll Free 1800 200 7000 | www.apexuniversity.co.in | Ph.: 0141-6660999

Apply Now

	a. What is the difference between the two areas shown as 'Under Flow' and 'Under Lift' system of irrigation. b. Name any four districts that are benefited by the command area of the canal in stage I and stage II **For visually impaired candidates (in place of Q. No. 24)** a. How has the introduction of Indira Gandhi Canal irrigation in the dry lands of Rajasthan influenced the environmental conditions of the region positively? Explain in three points. b. Name any four districts benefitted by the Indira Gandhi Canal irrigation system.	 3 2
Q25	Classify industries on the basis of the raw material used. Explain each of them with examples. **OR** Explain why high-tech industries in many countries are being attracted to the peripheral areas of major metropolitan centres?	5
Q26	"The modern economic development in the world is mainly the result of the development of Quaternary Service." Explain the statement with suitable examples.	5
Q27	What are the modes by which cyber space will expand the contemporary economic and social space of humans? **OR** Which are the major regions of the world having a dense network of airways? Explain with examples.	5
Q28	Land degradation caused by human made processes are more harmful than natural processes in India. Analyse the statement with suitable examples. **OR** How has Noise pollution become hazardous in many big cities of India? Explain by giving suitable examples.	5
Q29	On the outline map of India mark and indicate the following features (**any five**) a. State having highest urban population b. Software technology park of Telangana c. International airport located in Assam d. Eastern terminal point of Golden Quadrilateral e. Copper mine located in Rajasthan f. Bauxite mines in Odisha g. Southern terminal station of North-South corridor.	5

Toll Free 1800 200 7000 | www.apexuniversity.co.in | Ph.: 0141-6660999

Apply Now

	For visually impaired candidates (in place of Q. No. 29)Attempt any five a. Which state in India has highest urban population? b. Name the Software technology park of Telangana. c. Name the international airport located in Assam. d. Which is the eastern terminal of Golden Quadrilateral? e. Name the copper mines of Rajasthan. f. Write the name of Bauxite mine of Odisha. g. Which is the southern terminal of North South Corridor?	1x5=5
Q30	On the given political map of the world, following five features are shown. Identify these features with the help of the given key and write them on the blanks marked **A** , **B** , **C** , **D** and **E** **A.** A Mega city **B.** A major sea-port **C.** Grasslands of Africa with extensive commercial grain farming **D.** An important Shipping Canal **E.** Industrial region of the US. **For visually impaired candidates (in place of Q. No. 30)** a. Write the name of Mega City located in Western India. b. Name the major seaport located on the Pacific coast of Canada. c. Name the Grasslands of Africa with extensive Commercial grain farming. d. Which is the important waterway of Central America? e. Name the Industrial region of Eastern U.S.A.	5 1x5

Toll Free 1800 200 7000 | www.apexuniversity.co.in | Ph.: 0141-6660999

Apply Now

Q29

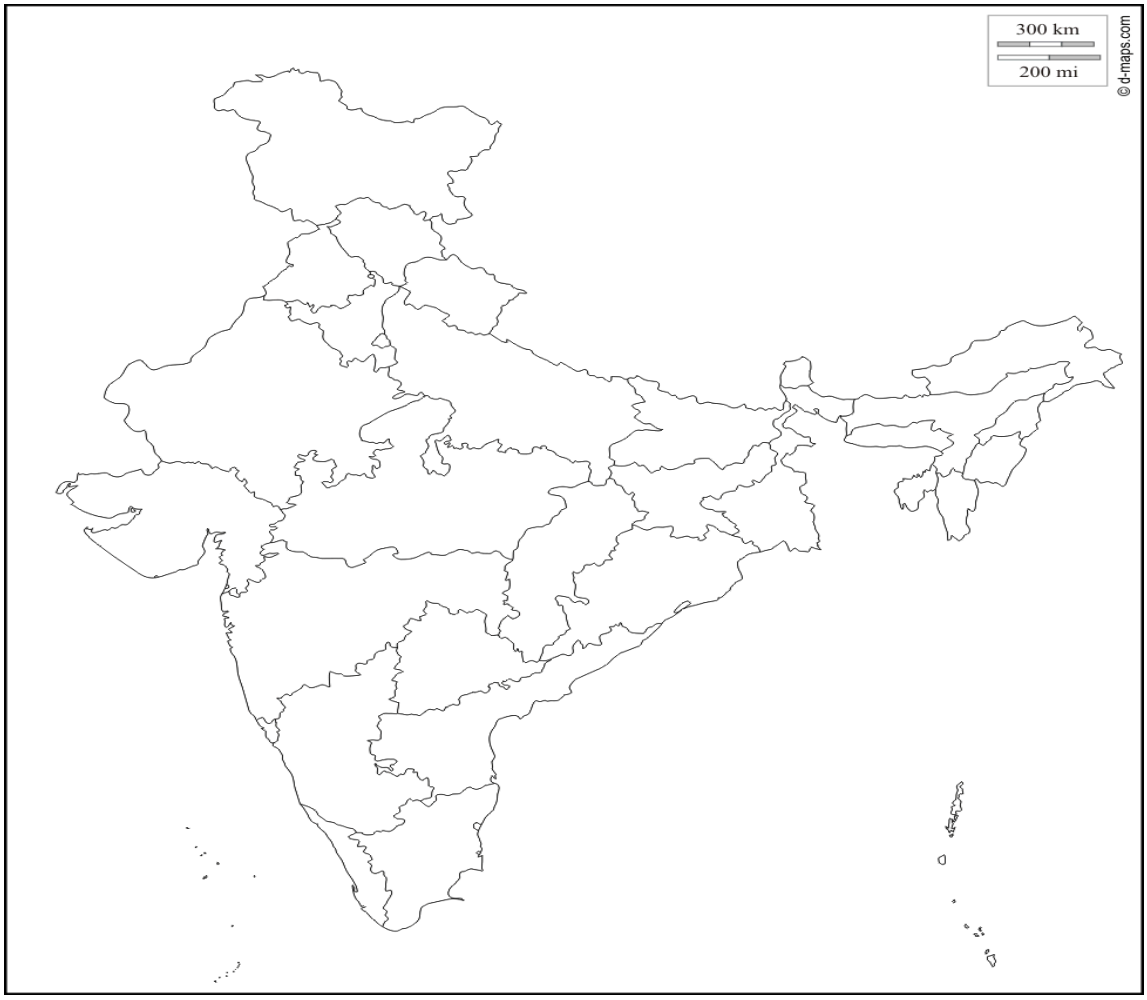

Toll Free 1800 200 7000 | www.apexuniversity.co.in | Ph.: 0141-6660999

Apply Now

Q30

–

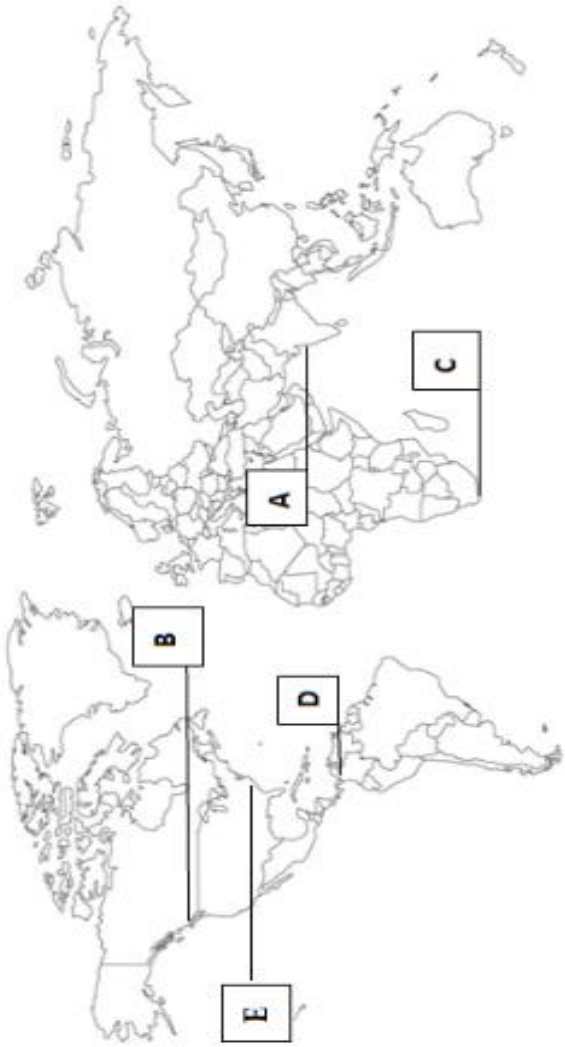

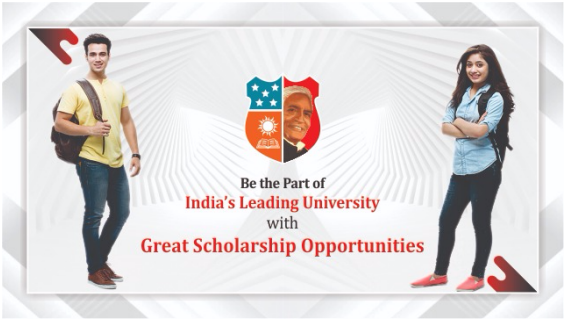

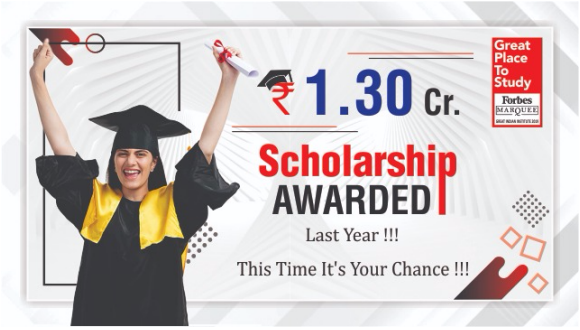

INTERNATIONAL COLLABORATION
with Top Chartered Bodies of UK (United Kingdom)
ACCA ISDC Connect IQA Institute of Analytics
ADMISSIONS OPEN 2020
Call: 0141-6660999
www.apexuniversity.co.in

Toll Free 1800 200 7000 | www.apexuniversity.co.in | Ph.: 0141-6660999